Name: _____ Primary 5-a-day Bronze

10th May

8×5

$180 - 25$

Here is part of a number line

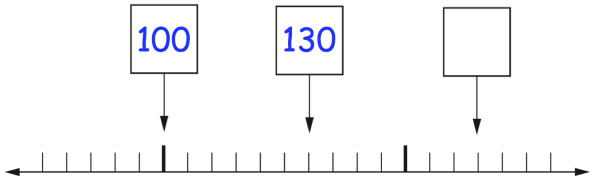

Write in the missing number

Write these numbers in order, from smallest to largest

186 108 168 180

smallest largest

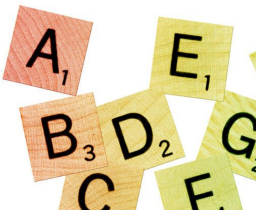

Sophia scores 92 points
Brian scores 65 points

How many **more** points does Sophia score than Brian?

© Corbettmaths 2017