Name: _____ Primary 5-a-day Silver

18th May

$$\begin{array}{r} 2\ 8\ 5\ 1 \\ +\ 2\ 6\ 8\ 3 \\ \hline \end{array}$$

$\frac{2}{3}$ of 18

Reflect the shape in the mirror line

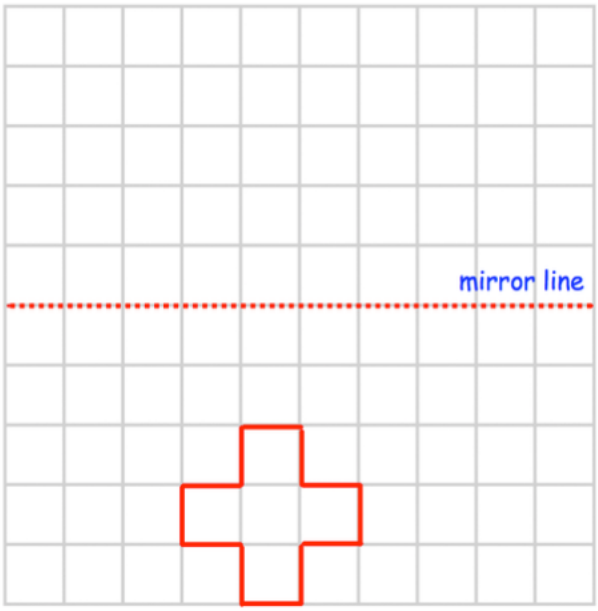

Reflect the shape in the mirror line

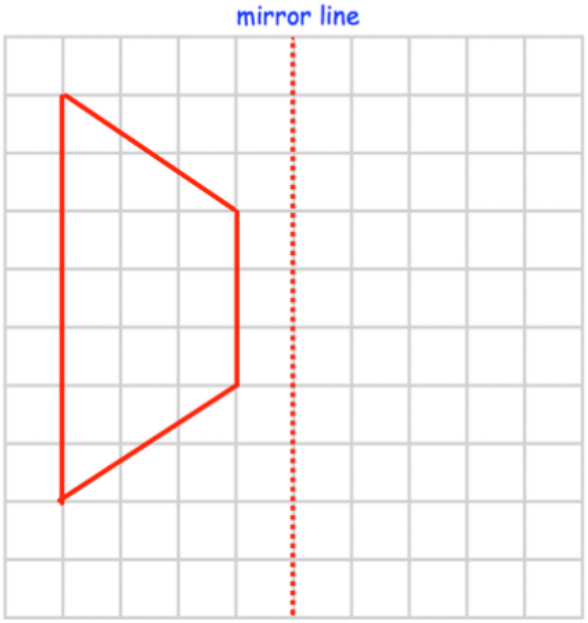

One book weighs the same as 150 drawing pins.

One hole-punch weighs the same as 600 drawing pins.

How many books weigh the same as one hole-punch?

© Corbettmaths 2017