Name: _____ Primary 5-a-day Gold

20th May

$$90{,}000 \div 100$$

$$\begin{array}{r} 97 \\ \times \quad 91 \\ \hline \end{array}$$

Work out the area of the triangle

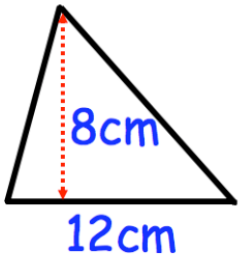

Reflect the shape in the red mirror line

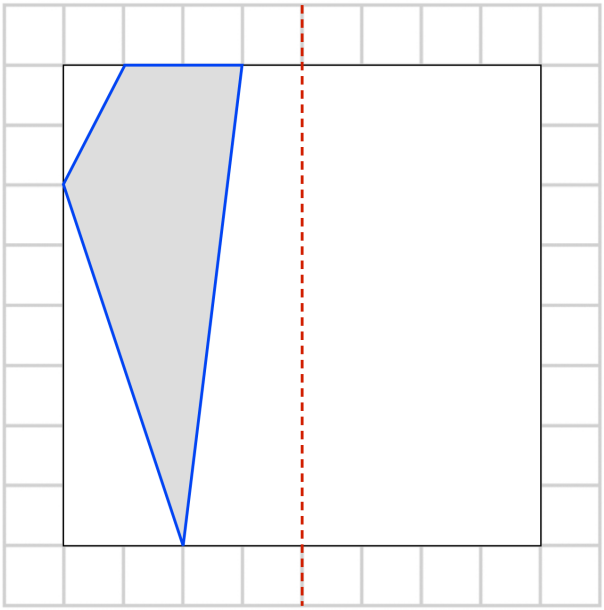

Translate triangle B 3 squares **right** and 1 square **up**

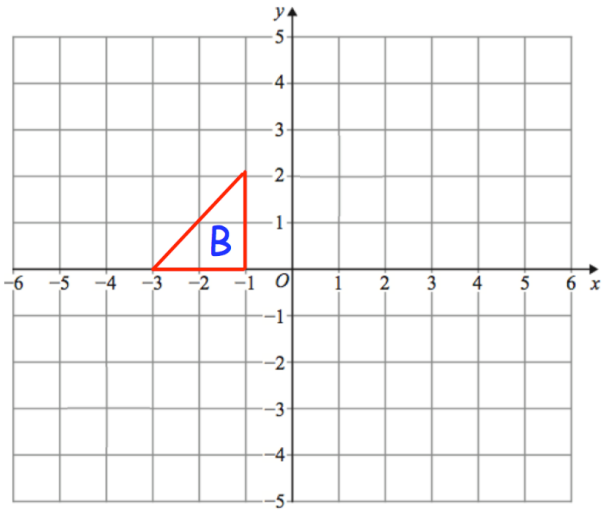

© Corbettmaths 2017