Name: _____ Primary 5-a-day Bronze

8th June

Double 51

$5 \times 3 \times 2$

Muhammad is given £8 pocket money each week.

He is saving for a computer game that costs £64.

How many weeks will it take Muhammad to save enough money?

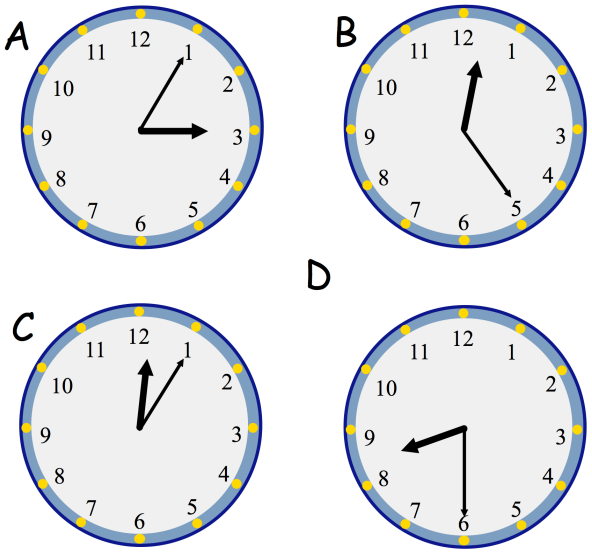

Which clock shows the time Hannah arrives at school in the morning?

Which clock shows the time that Hannah finishes school each day?

© Corbettmaths 2017