Name: _____ Primary 5-a-day Bronze

29th June

$$100 - 21$$

$$3 \times 12 = 4 \times \square$$

Ted scores 75 points
Claire scores 48 points

How many **more** points does Ted score than Claire?

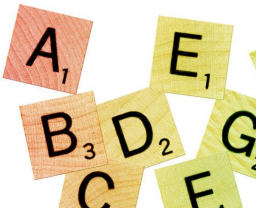

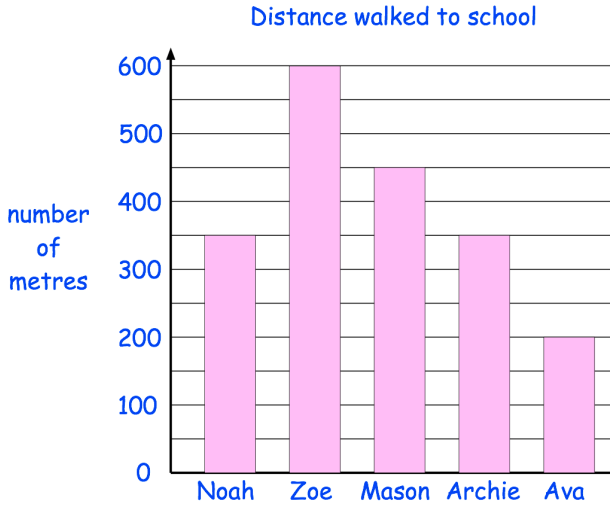

Who walks the shortest distance to school?

Which two children walk the same distance to school?

© Corbettmaths 2017