Name: _____ Primary 5-a-day Silver

**29th June**

$348 \div 3$

$\frac{3}{5}$ of $30$

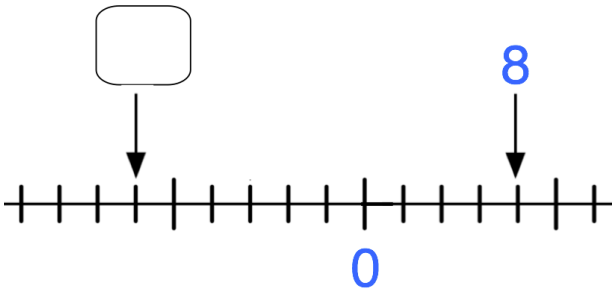

Write the missing number in the box

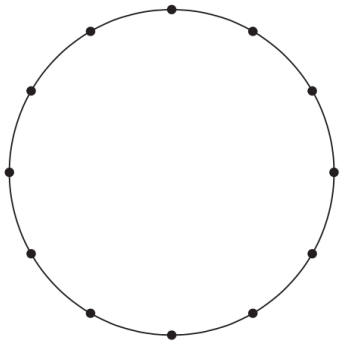

Here is a circle with 12 equally spaced points.

Join 3 points to make a right-angled triangle

Write the number 60 in Roman numerals

© Corbettmaths 2017