Name: _____ Primary 5-a-day Silver

1st July

$\frac{3}{4}$ of 24

512×3

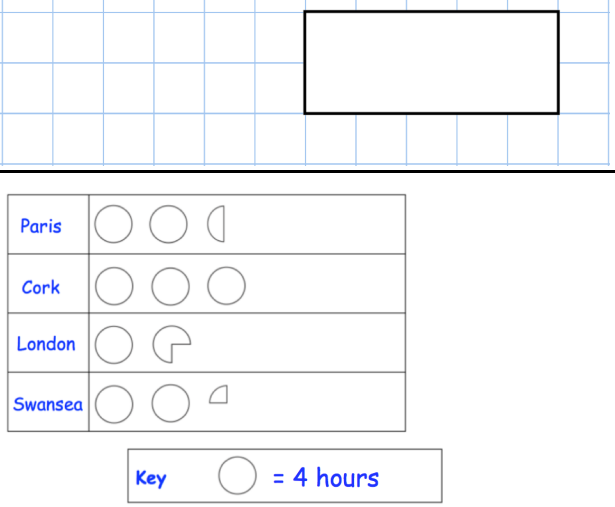

How many hours of sunshine did **Paris** have?

Which city had the **least** amount of sunshine?

How many **more** hours of sunshine did **Cork** have than **Paris**?

Write the correct sign **=**, **<** or **>** in each circle

10 + 2 ◯ 9 + 3

10 ÷ 2 ◯ 9 ÷ 3

10 - 2 ◯ 9 - 3

© Corbettmaths 2017