Name: _____ Primary 5-a-day Silver

8th July

8×12

$548 + 381$

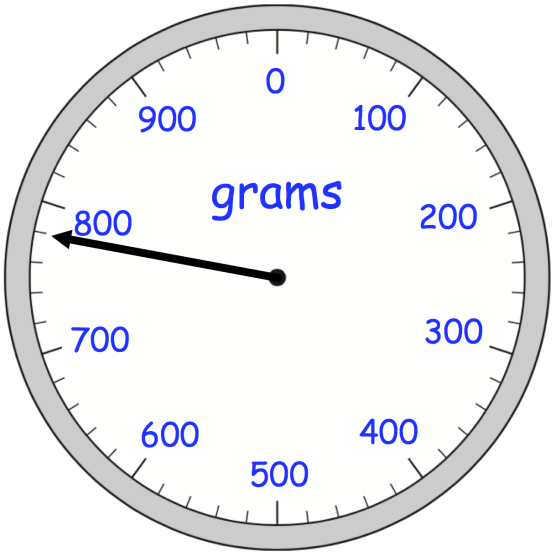

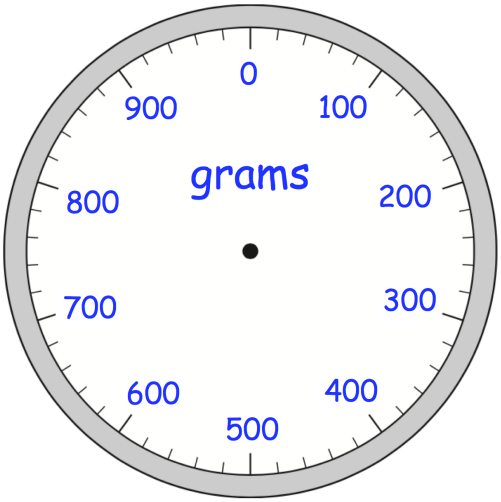

Steven places some oranges on a weighing scale.

He takes away one orange.
The mass goes down by 160 grams.

Draw the pointer in its new position

Tom and Emma each buy a toy.

Tom pays with a £5 note and gets £1.35 change.

Emma's toy cost £6

How much more does Emma's toy cost than Tom's toy?

© Corbettmaths 2017