Food chains and Food webs

Food chains:

Food chain 1:			
Grass hopper	Hawk	Snake	Rat

Food chain 2:			
Grass	Bird	Cat	Snail

Food chain 3:			
Grass	Fox	Rabbit	Bear

Food chain 4:			
Shrimp	Seal	Cod	Polar bear

Trophic level	Food chain 1	Food chain 2	Food chain 3	Food chain 4
Primary Producer				
Primary Consumer				
Secondary Consumer				
Tertiary Consumer				
Quaternary Consumer				

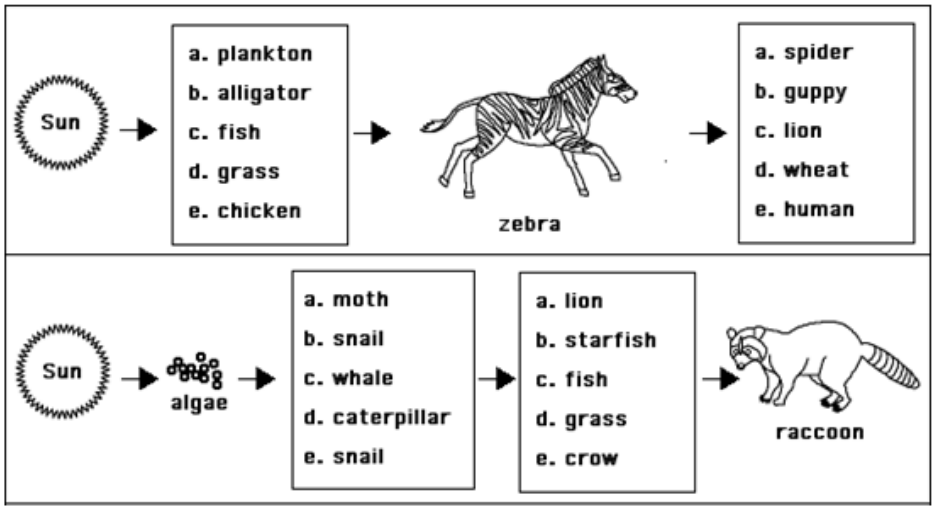

Select for each box the animal that would fit the best in the food chain:

Questions

1. What do the arrows in a food chain represent? _____

_____

2. A food chain starts with an _____ source.

3. Organisms that make their own food are called _____

or _____.

4. Organisms that eat plants are called _____

or _____.

5. An animal with no natural enemies is a _____.

Food webs:

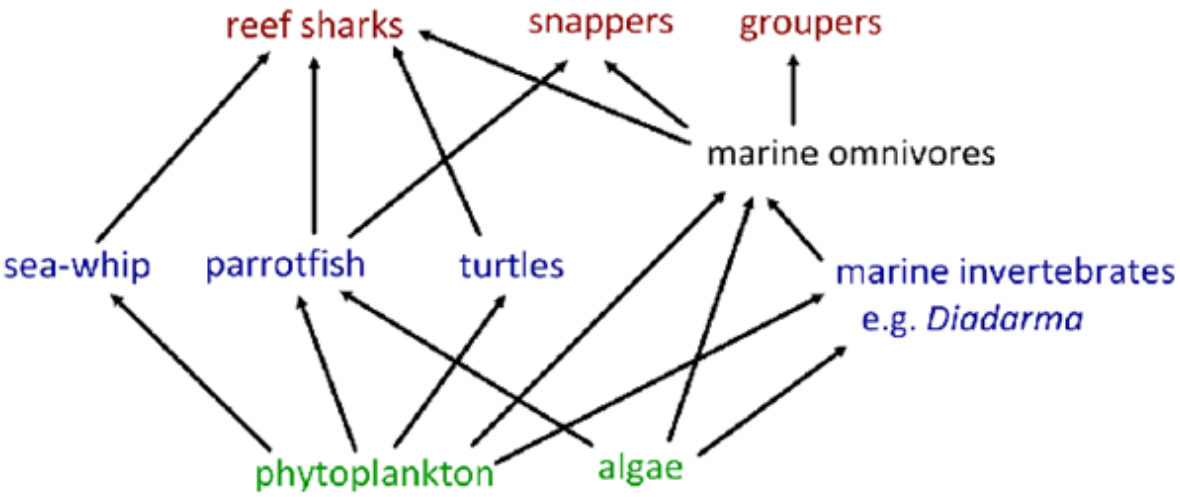

Look at this food web and answer the questions:

Can you pick out:

1. A three-step food chain?

2. A four-step food chain?

Some organisms can fit into more than one trophic level.
Give two examples from this food web.